Symmetrical Shapes

A symmetrical shape has two halves that look like mirror images of each other.
An asymmetrical shape has two halves that **do not** make a mirror image.

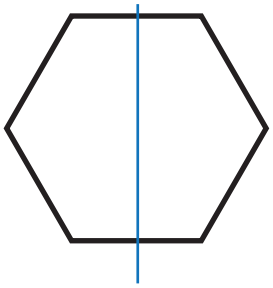

symmetrical

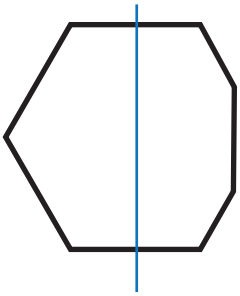

asymmetrical

Are these shapes symmetrical? Circle the correct answer.

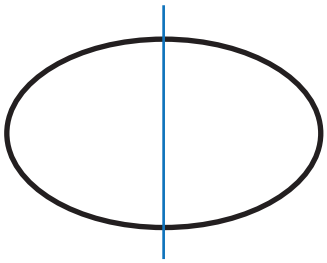

symmetrical asymmetrical

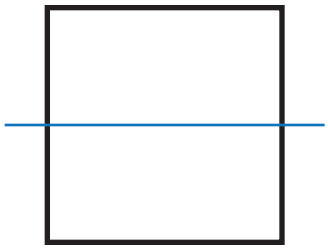

symmetrical asymmetrical

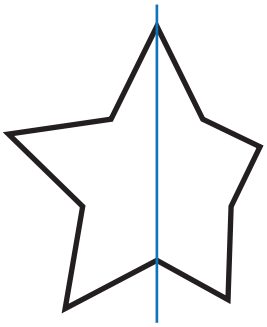

symmetrical asymmetrical

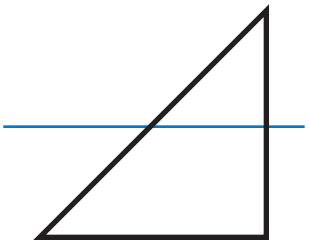

symmetrical asymmetrical

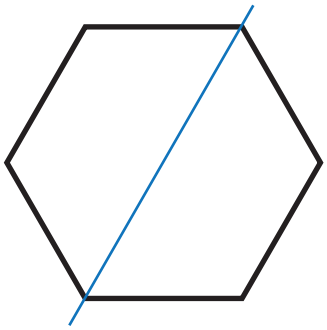

symmetrical asymmetrical

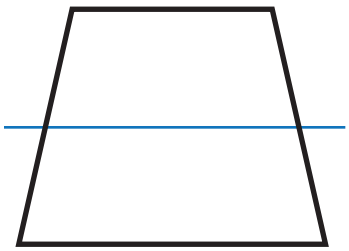

symmetrical asymmetrical

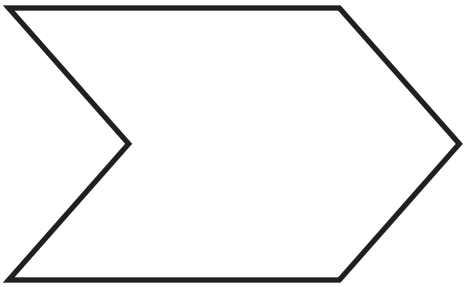

Draw a line of symmetry through the shape below.

Draw your own symmetrical shape!

© 2007 - 2020 Education.com

Name _____ Date _____

Polygon Practice

1. Look at each of the polygons below. Then write the name of each shape on the line.

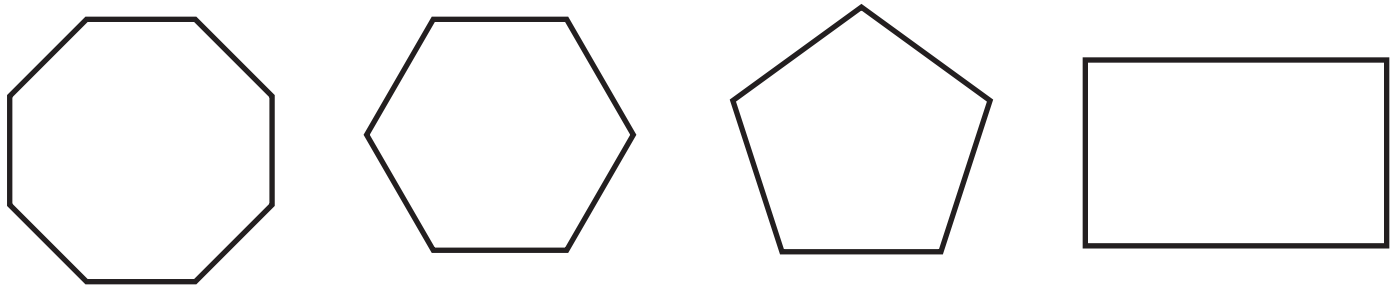

_____ _____ _____ _____

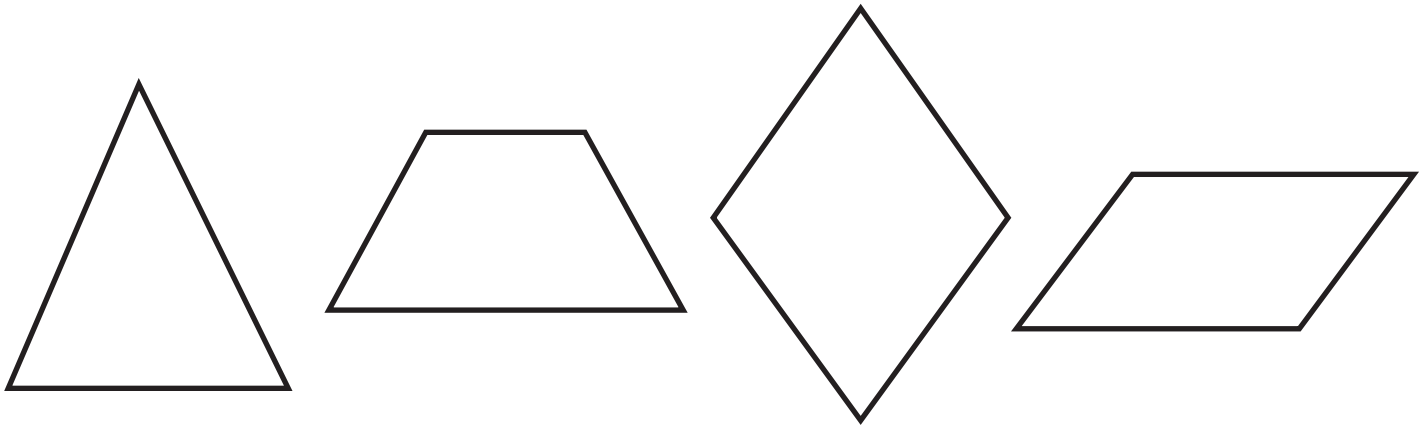

_____ _____ _____ _____

2.

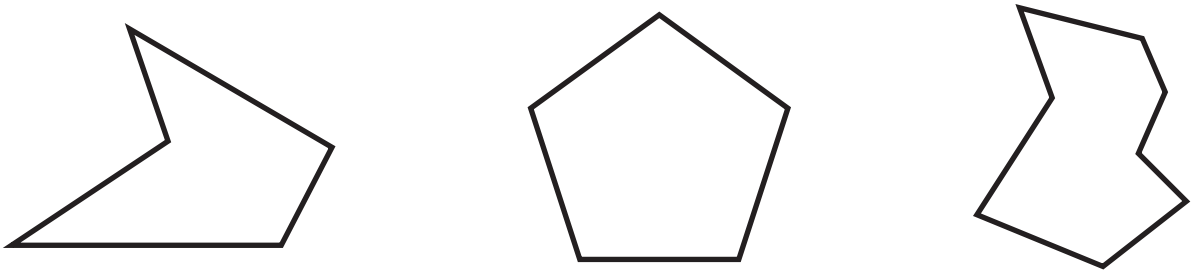

Circle the shape that is a regular polygon.

education.com

Copyright © 2018 Education.com LLC All Rights Reserved
More worksheets at www.education.com/worksheets

Math
Geometry

Lines, Line Segments, and Rays

A line is a path that extends in two directions with no end.

A line segment is a path that has two fixed end points.

A ray is a path that has one end point and extends infinitely in the other direction.

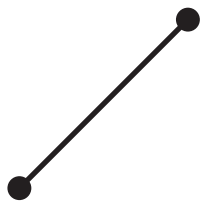

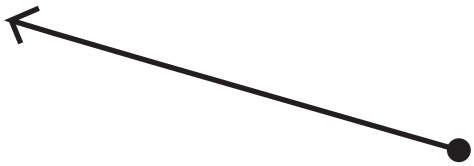

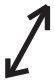

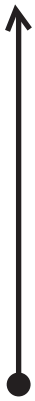

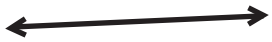

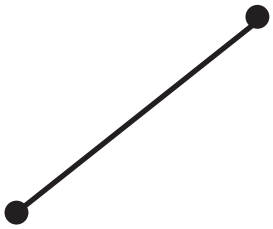

Look at the pictures below. Label them whether they are lines, line segments, or rays.

Draw a line segment here.	Draw a ray here.	Draw a line here.

© 2007 - 2020 Education.com

Parallel and Perpendicular lines

Elouisa the Eel

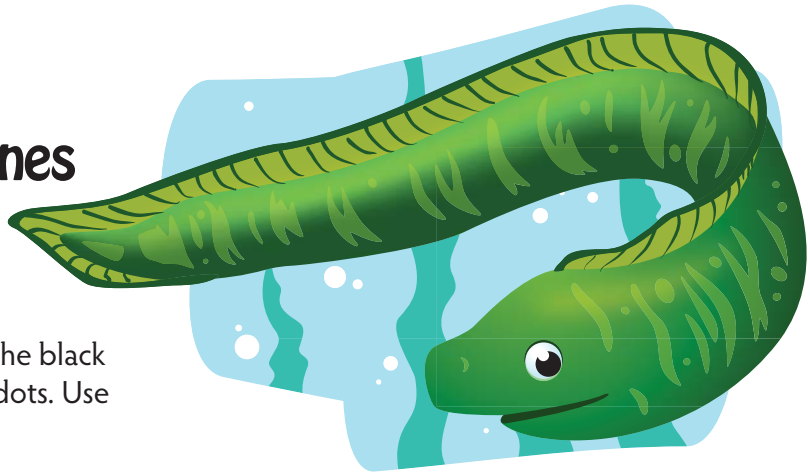

Elouisa the Eel needs help learning parallel and perpendicular lines. Draw parallel lines through the black dots and perpendicular lines through the white dots. Use a ruler to help you draw straight lines.

● Parallel ○ Perpendicular

1

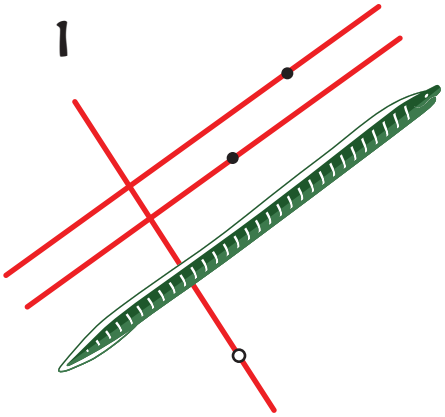

2

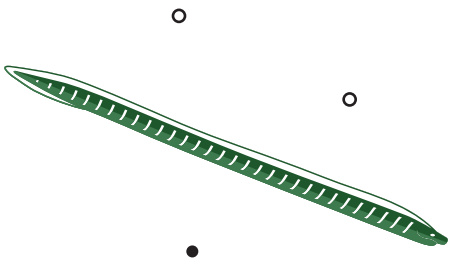

3

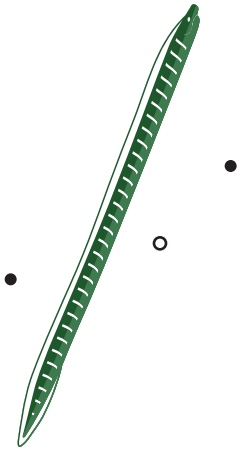

4

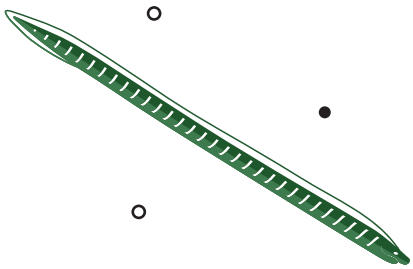

5

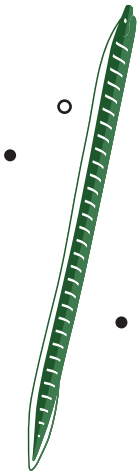

6

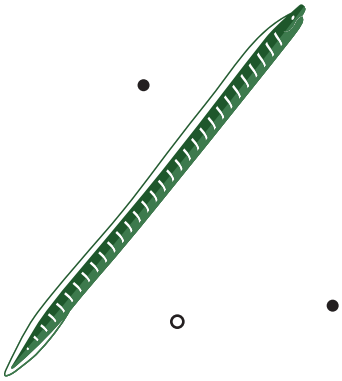

7

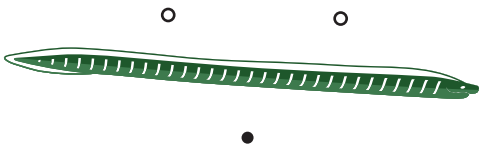

8

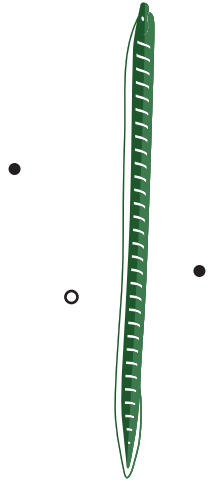

9

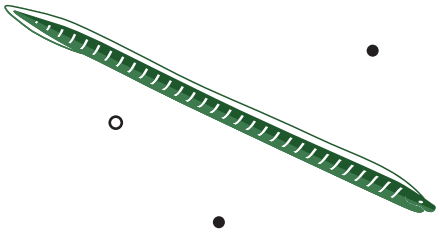

Copyright 2010-2011 Education.com

Name: _____ Date: _____

Know Your Angles

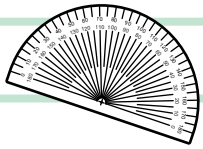

An acute angle is between 0 and 90 degrees.

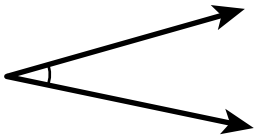

Acute

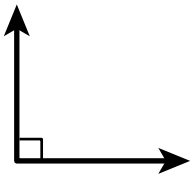

A right angle is 90 degrees.

Right

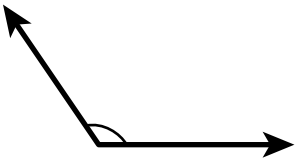

An obtuse angle is between 90 and 180 degrees.

Obtuse

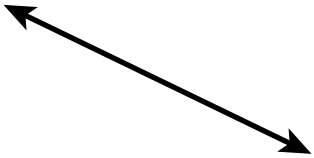

A straight angle is 180 degrees.

Straight

There are four types of angles: acute, right, obtuse, and straight. Identify and classify the following angles.

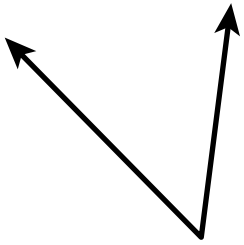

Angle: _____

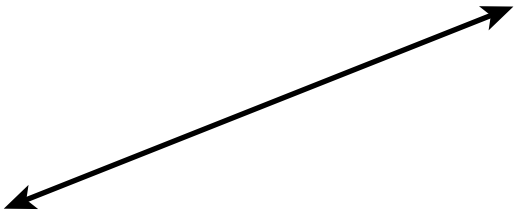

Angle: _____

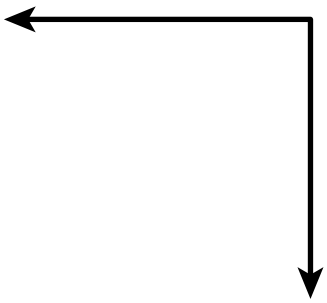

Angle: _____

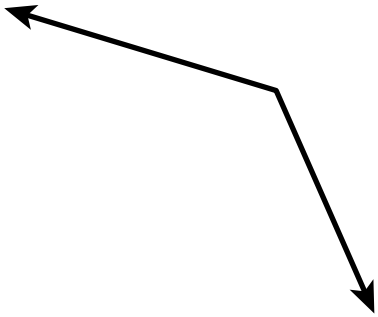

Angle: _____

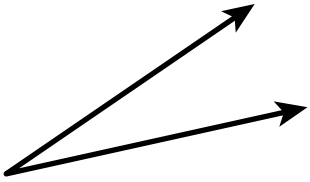

Angle: _____

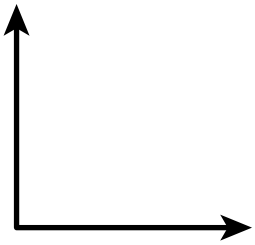

Angle: _____

© 2007 - 2020 Education.com

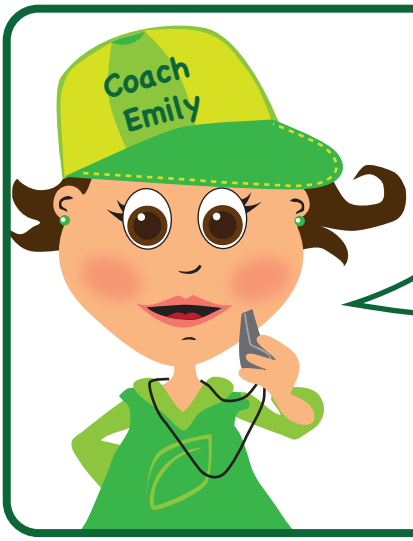

Geometry : Angles

An *angle* is made up of two rays that share a common endpoint. The *vertex* of an angle is the point where the two rays meet.

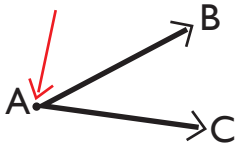

An *acute* angle is less than 90°

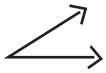

An *obtuse* angle is more than 90°

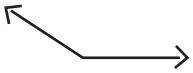

A *right* angle is equal to 90 °

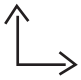

Name each angle and write down the letter that represents its *vertex*.

1)

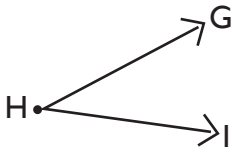

Angle: _____

Vertex: _____

2)

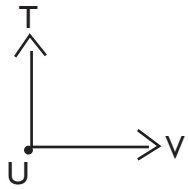

Angle: _____

Vertex: _____

3)

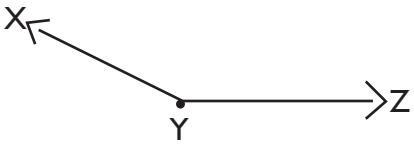

Angle: _____

Vertex: _____

1)

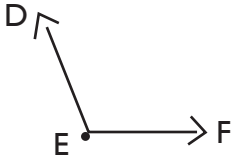

Angle: _____

Vertex: _____

2)

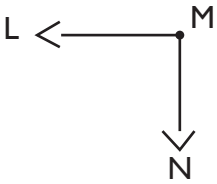

Angle: _____

Vertex: _____

3)

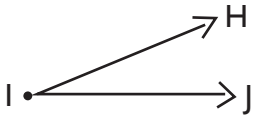

Angle: _____

Vertex: _____

1)

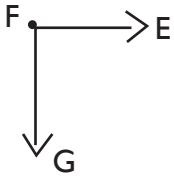

Angle: _____

Vertex: _____

2)

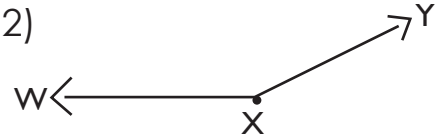

Angle: _____

Vertex: _____

3)

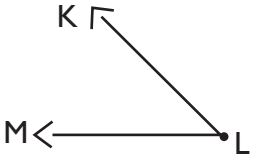

Angle: _____

Vertex: _____

1) An angle measuring less than 90° is called an _____ angle.

2) An angle measuring exactly 90° is called a _____ angle.

3) An angle measuring more than 90° is called an _____ angle.

© 2007 - 2020 Education.com

Your Half, My Half

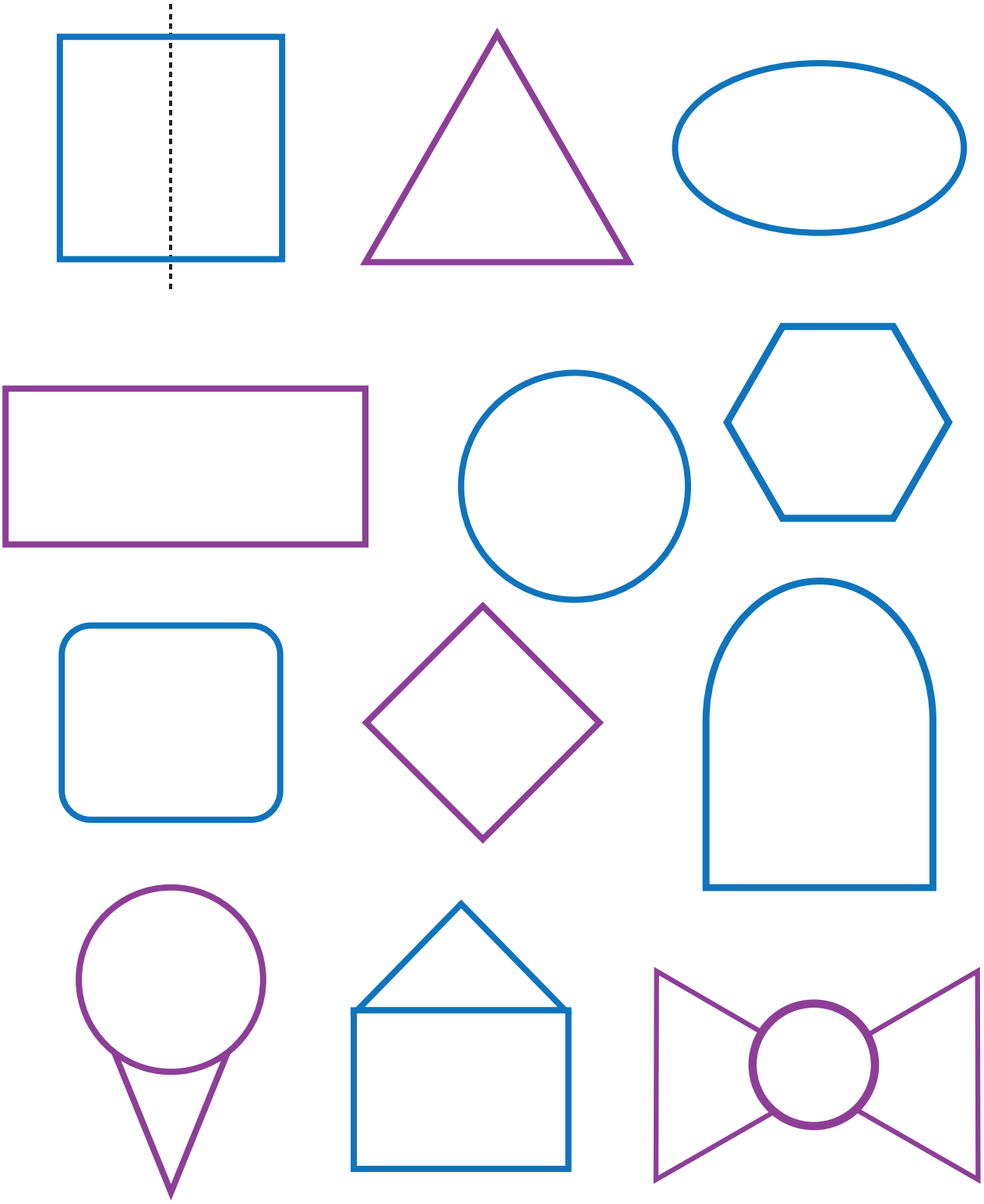

Can you draw a line to divide these shapes in half evenly?
Some shapes can be divided two different ways.

© 2007 - 2020 Education.com

Name: _____ Date: _____

All Kinds of Polygons

Decide if each figure is a polygon. If it is, write the name on the line.

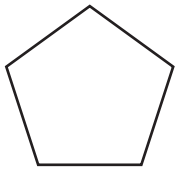

_____

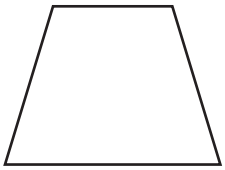

_____

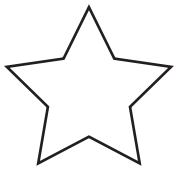

_____

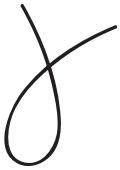

_____

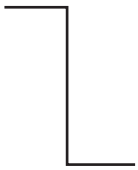

_____

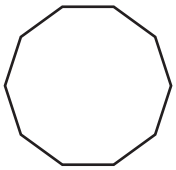

_____

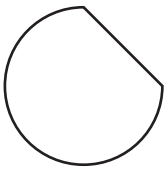

_____

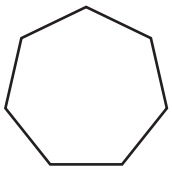

_____

Draw two congruent polygons below.

Identify the points, lines, line segments, and rays.

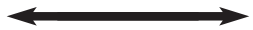

_____

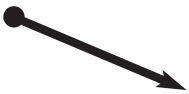

_____

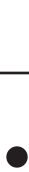

_____

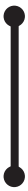

_____

Draw each of the polygons below.

a. Regular pentagon b. Irregular hexagon c. Regular octagon

© 2007 - 2020 Education.com